July

Week 1

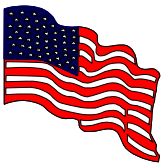
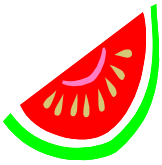
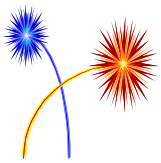

2nd Grade

Sunday

Fact of the Week

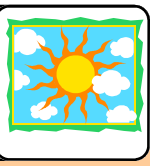

July 4th celebrates our nation's birthday.

Monday

Monday

68	17
+ 21	- 7

Allison ate 10 chocolate chip cookies. Jordan ate 6 cookies. How many more did Allison eat?

_____

Tuesday

Tuesday

96	146
+ 23	- 24

Melissa saw 8 sea gulls. Then she saw 5 more. How many did she see in all?

_____

Wednesday

Wednesday

86	14
+ 23	- 7

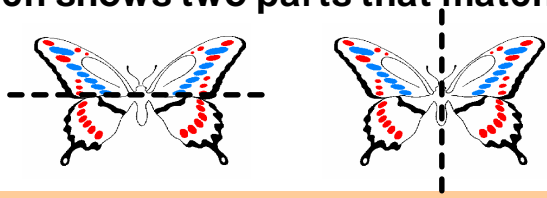

Which shows two parts that match?

Thursday

Thursday

31	132
- 10	+ 464

You can buy 3 pencils for a dime. How many pencils can you buy with 3 dimes?

_____

Friday

Friday

Write the missing numbers.

10 ___ 14 ___ 18

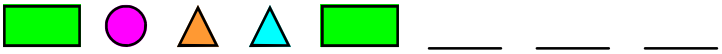

Finish the pattern.

Saturday

Saturday

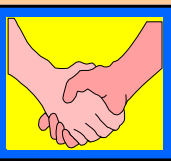

What Random-Act-of-Kindness were you involved in this week?

Journal Entries:

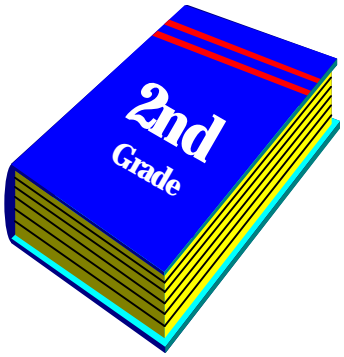

Week 1

The Fourth of July is a national holiday. People celebrate by marching in parades, having picnics and watching fireworks. Describe your holiday celebration to a friend. Tell about your day, what you enjoyed most and why.

Book Corner:

What book have you decided to read for the month of July?

Title:

Author:

Challenge Corner:

Philadelphia is called the birthplace of our nation. Why?

July

Week 2

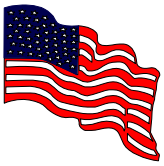
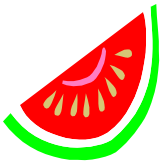
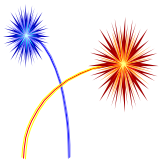

2nd Grade

Sunday

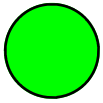

Fact of the Week

It takes the earth exactly 365 days, 6 hours, 9 minutes and 9.5 seconds to complete 1 revolution around the sun.

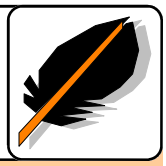

Monday

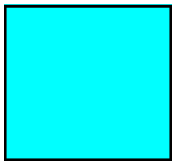

Monday

$$\begin{array}{r} 36 \\ +\ 43 \\ \hline \end{array} \qquad \begin{array}{r} 18 \\ -\ 9 \\ \hline \end{array}$$

Alex read 15 books on Monday. She read 5 books on Tuesday. How many more did she read on Monday than Tuesday?

_____

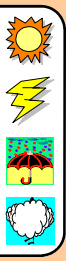

Tuesday

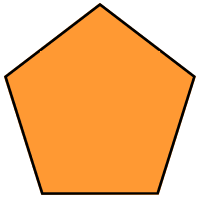

Tuesday

$$\begin{array}{r} 4 \\ 6 \\ +\ 2 \\ \hline \end{array} \qquad \begin{array}{r} 49 \\ -\ 25 \\ \hline \end{array}$$

Mitchell went to the Phillies game. He ate 3 hot dogs. They cost $1.00 each. How much did he spend?

_____

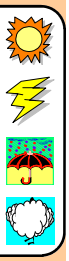

Wednesday

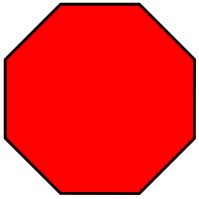

Wednesday

$$\begin{array}{r} 20 \\ +\ 46 \\ \hline \end{array} \qquad \begin{array}{r} 87 \\ -\ 26 \\ \hline \end{array}$$

The cub scouts went to the circus. There were 25 scouts and 10 adults. How many people went to the circus?

_____

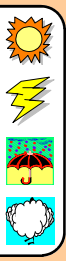

Thursday

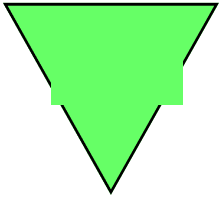

Thursday

$$\begin{array}{r} 65 \\ +\ 23 \\ \hline \end{array} \qquad \begin{array}{r} 96 \\ -\ 24 \\ \hline \end{array}$$

Kevin invited 15 friends over to play. Only 8 friends were able to play. How many couldn't play?

_____

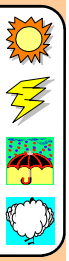

Friday

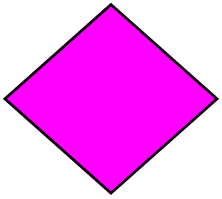

Friday

$$\begin{array}{r} 14 \\ +\ 5 \\ \hline \end{array} \qquad \begin{array}{r} 16 \\ -\ 8 \\ \hline \end{array}$$

Ashley went swimming. She started swimming at noon and swam for 3 hours. What time did she finish swimming?

_____

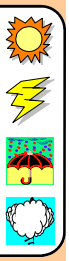

Saturday

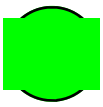

Saturday

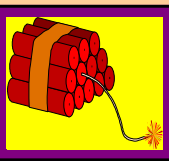

Summer Safety Tip

Fireworks are fun to watch but they are dangerous. Never touch fireworks ... let adults handle them. Watch from a safe distance.

Journal Entries:

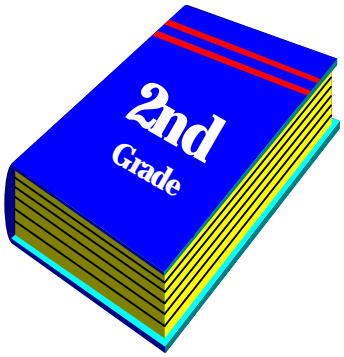

Week 2

Pretend your birthday is next Saturday. Write an invitation to your party. Be sure to include where, when, for whom, time and date. Don't forget to decorate it.

Dear _____,

Please come to a _____

Day _____

Time _____

Place _____

Book Corner:

Find 5 compound words.

What page are you on?

Challenge Corner:

Make a safety poster about what to do if it thunders and lightnings.

Journal Entries:

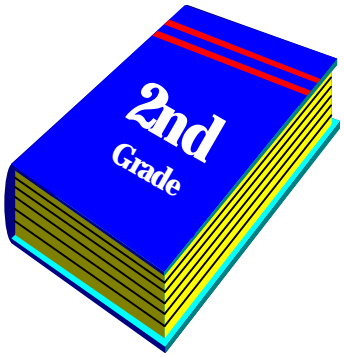

Week 3

On your birthday, you received lots of gifts. Write a thank you note to a friend or relative for you favorite gift. Don't forget to begin with your friend's or relative's name and sign the note also.

_____

_____

_____

_____ ,

_____

_____

_____

_____

_____

_____

Love, _____

_____

_____

Book Corner:

Find five words with endings added to them. Write the words. Then write each root word.

What page are you on now?

Challenge Corner:

What American holiday does Bastille Day remind you of? Why?

July

Week 3

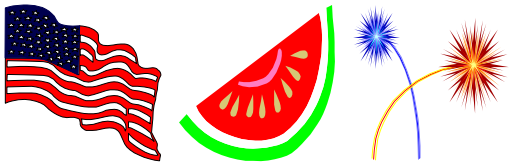

2nd Grade

Sunday

Fact of the Week

July 14 is Bastille Day in France which in 1789 signaled the beginning of the French Revolution. It is celebrated with parades, flags, and fireworks.

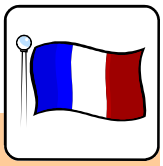

Monday

Monday

$$\begin{array}{r} 4 \\ 6 \\ +\ 3 \\ \hline \end{array} \qquad \begin{array}{r} 36 \\ +\ 21 \\ \hline \end{array}$$

Shane has 15 cars. Daniel has 26. How many more does Daniel have than Shane?

_____

Tuesday

Tuesday

8 + 6 = _____

3 + _____ = 12

If you have 3 tens and 6 ones, what number is it?

_____

Wednesday

Wednesday

$$\begin{array}{r} 9 \\ +\ 8 \\ \hline \end{array} \qquad \begin{array}{r} 11 \\ -\ 7 \\ \hline \end{array}$$

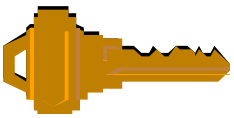

Use a centimeter ruler. How long is the key?

_____

Thursday

Thursday

$$\begin{array}{r} 36 \\ +\ 42 \\ \hline \end{array} \qquad \begin{array}{r} 76 \\ -\ 24 \\ \hline \end{array}$$

It is five o'clock.
What time will it be in 3 hours?

_____

Friday

Friday

$$\begin{array}{r} 15 \\ +\ 23 \\ \hline \end{array} \qquad \begin{array}{r} 6 \\ 4 \\ +\ 3 \\ \hline \end{array}$$

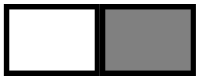

Write the fraction of the part that is shaded.

Saturday

Saturday

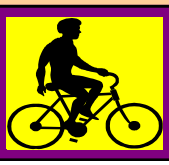

Summer Safety Tip

Bike Safety:

- wear a helmet
- avoid busy streets
- follow traffic rules

July

Week 4

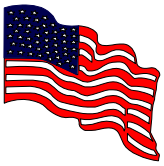
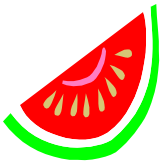
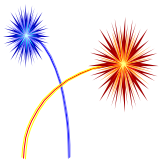

2nd Grade

Sunday

Fact of the Week

The platypus and spiney anteater are the only mammals that lay eggs.

Monday

Write in order from least to greatest.

231 141 114 132

____ ____ ____ ____

Use coins to solve. Nicole has three dimes, one nickel, and five pennies. How much money does she have?

_____

Tuesday

$$\begin{array}{r} 56 \\ -\ 31 \\ \hline \end{array} \qquad \begin{array}{r} 44 \\ +\ 44 \\ \hline \end{array}$$

Casey has 46 stars, Amy has 10 stars. How many stars do the children have together?

_____

Wednesday

12 - 5 = _____
6 + 6 = _____
13 - 7 = _____
8 + 4 = _____

What is the number pair?
The sum is 6.
The difference is 0.

_____

Thursday

$$\begin{array}{r} 90 \\ +\ 3 \\ \hline \end{array} \qquad \begin{array}{r} 18 \\ -\ 9 \\ \hline \end{array}$$

Today is a Thursday in July. Look at a calendar. How many Thursdays are there in July? Write the dates.

Friday

6 + _____ = 15

7 + _____ = 14

What day of the week will August begin on?

_____

Saturday

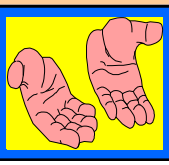

What Random-Act-of-Kindness were you involved in this week?

Journal Entries:

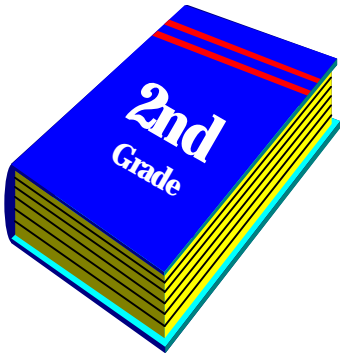

Week 4

Make sun tea.
Fill a large glass with cold water. Add a tea bag. What do you see when you add the tea bag to the water? Feel the glass. How does it feel? Describe it. Place the glass in a sunny spot. Watch it for a few hours. How does the glass feel now? How did the sun help you make tea? Enjoy your tea!

Book Corner:

Now that you've completed reading your first book, turn to the suggested activity page and do the assignment.

Challenge Corner:

Complete the following:

1 pint	= ____	cups
1 quart	= ____	cups
1 quart	= ____	pints
1 gallon	= ____	quarts

August Week 5

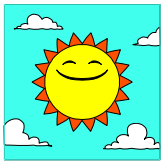
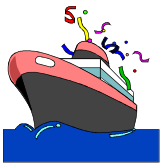
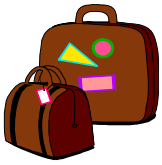

2nd Grade

Sunday

Fact of the Week

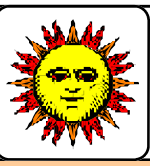

Although the sun is only a middle-sized star, it is so large that it could hold all the material in the solar system.

Monday

Finish the pattern.

7, 9, ___, 13

4, 6, ___, 10

Tom picked 5 roses.
Jay picked 3 roses.
Anne picked 4 roses.
Fill in the graph.

Tom					
Jay					
Anne					
0	1	2	3	4	5

Tuesday

$$\begin{array}{r} 15 \\ -\ 6 \\ \hline \end{array} \qquad \begin{array}{r} 10 \\ -\ 3 \\ \hline \end{array}$$

Use the graph above.

How many flowers did Tom and Jay pick in all? _____

How many more did Tom pick than Jay? _____

Wednesday

$$\begin{array}{r} 15 \\ -\ 9 \\ \hline \end{array} \qquad \begin{array}{r} 10 \\ +\ 3 \\ \hline \end{array}$$

How many pets do the children in Ms. Smith's class have?

_____

Number of Pets		
	Ms. Smith's Class	Mr. Jones' Class
Dogs	7	2
Cats	5	9
Fish	3	3

Thursday

$$\begin{array}{r} 4 \\ +\ 7 \\ \hline \end{array} \qquad \begin{array}{r} 6 \\ +\ 5 \\ \hline \end{array}$$

Use the graph above.

How many pets do the children in Mr. Jones' class have?

_____

Friday

$$\begin{array}{r} 91 \\ +\ 21 \\ \hline \end{array} \qquad \begin{array}{r} 46 \\ -\ 11 \\ \hline \end{array}$$

Use the graph above.

How many dogs do both classes have? _____

How many fish do all the students have? _____

Saturday

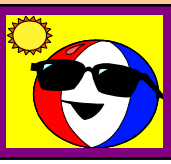

Summer Safety Tip

Wear a sunscreen to protect your skin when outside on sunny summer days

Journal Entries:

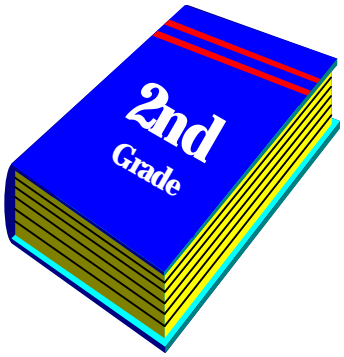

Week 5

Keep track of this week's weather. Make a chart and draw a picture of each day's weather.

Sunday	Monday	Tuesday	Wednesday	Thursday	Friday	Saturday

Pick the best day of this week and tell what you did. How did the weather affect your day?

Book Corner:

What book have you chosen for your second selection?

Title:

Author:

Challenge Corner:

What was the high temperature for each day? Listen to the radio or T.V. or have someone help you find it in the newspaper.

August Week 6

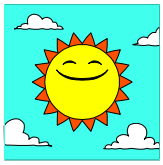
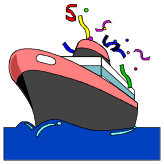
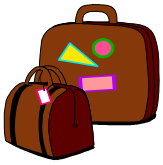

2nd Grade

Sunday

Fact of the Week

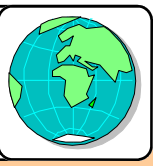

Many of you will be going to the shore this summer. Did you know that 3/4 of the earth's surface is water?

Monday

Write in order from greatest to least.

28, 35, 53, 82

___, ___, ___, ___

Joaquin collected 15 seashells on Monday. He collected 3 more on Tuesday. How many did he collect?

_____

Tuesday

Use + - or = signs.

7 __ 4 = 11
16 __ 8 = 8
15 __ 7 + 8

Demi read 10 books. Natasha read 5 more than Demi. How many did she read?

_____

Wednesday

3	
6	12
+ 2	- 2

Koby has 6 dimes and 2 nickels. How much money does he have?

_____

Thursday

3	8
+ 4	+ 2

There are 10 pieces of candy. There are 5 children. How many pieces of candy will each child get?

_____

Friday

9	8
- 1	- 5

Which plane figure is on the face of the solid shape? Draw it here.

Saturday

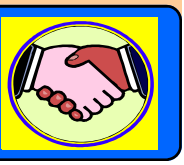

What Random-Act-of-Kindness were you involved in this week?

Journal Entries:

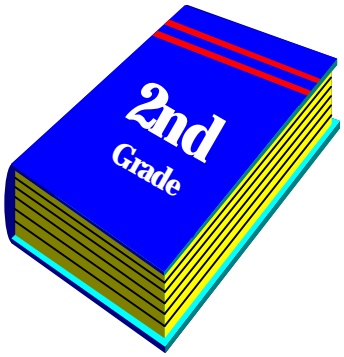

Week 6

Buy a small bag of M&M's or Skittles.

Group the candies by color. Make a graph.

List the colors and shade boxes for the number of candies of each color.

Write four questions about your graph. Ask a friend to answer them.

Color of Candy

	0	1	2	3	4	5	6	7	8	9	10	11	12	13	14	15

* Have fun eating your candy after you've completed your graph.

Book Corner:

Find two interesting words in your book. Use them in your own sentences.

What page are you on?

Challenge Corner:

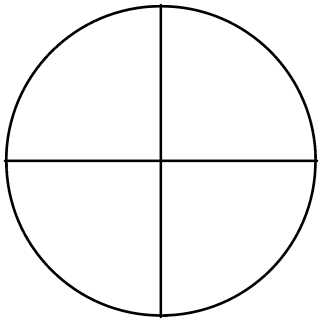

Color 3/4 of this figure blue.

What part is not colored?

_____

August Week 7

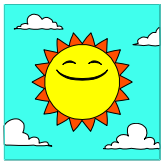
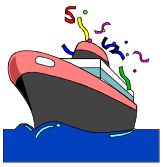
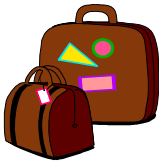

2nd Grade

Sunday

Fact of the Week

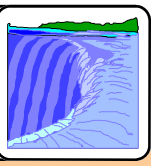

Most of the world's fresh water lies beneath the earth's surface. This water is more than 30 times the amount stored in the rivers, lakes and reservoirs combined.

Monday

7 + 10 = _____

15 - 5 = _____

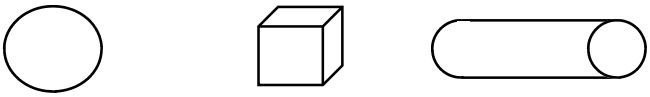

Match the shape with the name.

cylinder sphere cube

Tuesday

Finish the pattern.

15, 20, 25, 30, ____, ____

20, 30, 40, ____, ____

Zachary has written 5 thank you notes and 3 letters. How many letters and notes did he write?

Wednesday

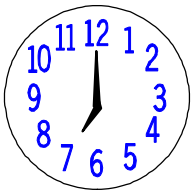

What time is it?

_____

Use the clock to the left.
Kelsey is going to the beach in half an hour. What time will she leave?

_____

Thursday

Fill in the missing numbers.

62, 63, ___, ___

Caroline and her parents drove to Sesame Place to play. She traveled 24 miles one way. How many miles did she travel both ways? _____

Friday

Which numbers come next?

89, ___, ___, ___

Whitney is riding the roller coaster. She rode it 3 times. Katie rode it 5 times. Beth rode it 2 times. How many times did the children ride the roller coaster? _____

Saturday

Summer Safety Tip

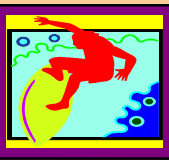

Remember never to swim alone. Always use the buddy system. Swim at guarded beaches and obey the lifeguards.

Journal Entries:

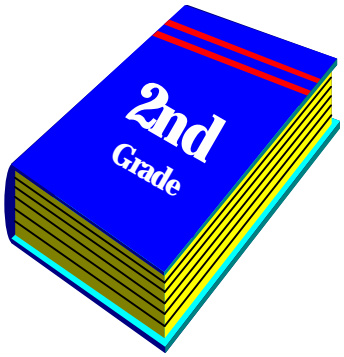

Week 7

It's fun to eat lunch outside on a nice summer day.

Plan a picnic with a friend. Write down your menu.

Design an invitation to your friend for the picnic lunch.

Menu

You are invited to a picnic

Day _____

Time _____

Place _____

Book Corner:

Illustrate a favorite part in your story.

What page are you on now?

Challenge Corner:

Put a saucer of salt water out on a sunny window sill. What do you see when the water has evaporated? What is left?

August

Week 8

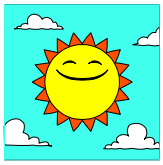
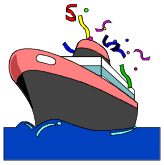
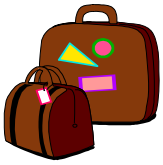

2nd Grade

Sunday

Fact of the Week

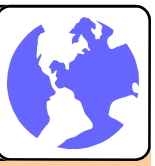

All of the oceans of the world are connected to each other. What ocean do you swim in at the shore?

Monday

Monday

76	93
+ 23	- 3

What shape comes next in the pattern?

○ △ ○ ○ △ △ ○ ○ ○ △ △ ___

Tuesday

Tuesday

54	49
+ 15	- 25

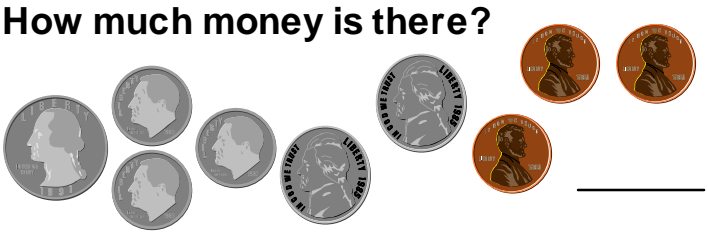

How much money is there?

_____

Wednesday

Wednesday

61	48
+ 22	- 40

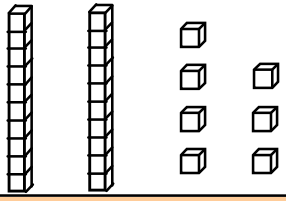

How many cubes are there in all?

_____

Thursday

Thursday

17	25
- 8	+ 3

Use coins for this problem.
Anna had 1 quarter, 4 dimes,
1 nickel, and 3 pennies. How much money does she have?

_____

Friday

Friday

95	12
+ 31	- 7

Ryan swam 20 yards in the swim meet. Harry swam 31 yards. How many more yards did Harry swim than Ryan?

_____

Saturday

Saturday

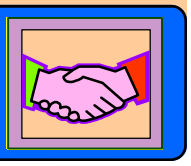

What Random-Act-of-Kindness were you involved in this week?

Journal Entries:

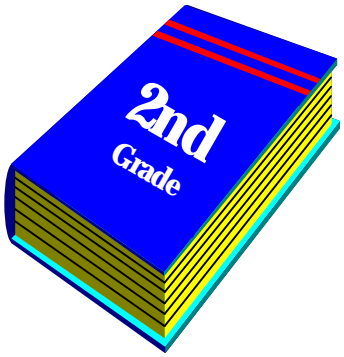

Week 8

Write about imaginary animals.

Look up at the sky and study the cloud formations. Do any of the clouds remind you of a particular animal, or perhaps an imaginary creature?

Write a story about your "picture in the sky".

Book Corner:

Now that you've completed your second novel, turn to the activity page and respond to your book.

Challenge Corner:

Make a list.

Look around your house. Name things for each geometric shape.

circle	cylinder
square	cube
rectangle	pyramid
triangle	sphere